CONTENTS

Telling Time: Hour 3
Telling Time: Half Hour 4
Telling Time: Hour and Half Hour—Review .. 5
Telling Time: Quarter After—Teaching Page .. 6
Telling Time: Quarter After 7
Telling Time: Quarter After 8
Drawing Hands: Quarter After 9
Drawing Hands: Quarter After 10
Matching the Correct Times 11
Matching Activity Times 12
Telling Time—Review 13
Telling Time: Quarter To—Teaching Page .. 14
Telling Time: Quarter To 15
Telling Time: Quarter To 16
Drawing Hands: Quarter To 17
Drawing Hands: Quarter To 18
Matching the Correct Times 19
Matching Activity Times 20
Telling Time—Review 21
One Hour Later—Teaching Page 22
One Hour Later 23
Two Hours Later—Teaching Page 24
Two Hours Later 25
Telling Time: Five-Minute Intervals—
Teaching Page 26
Five Minutes Past Hour—Teaching Page ... 27
Five Minutes Past Hour 28
Five Minutes Past Hour 29
Ten Minutes Past Hour—Teaching Page .. 30
Ten Minutes Past Hour 31
Ten Minutes Past Hour 32
Twenty Minutes Past Hour—
Teaching Page 33
Twenty Minutes Past Hour 34
Twenty Minutes Past Hour 35
Twenty-Five Minutes Past Hour—
Teaching Page 36
Twenty-Five Minutes Past Hour 37
Twenty-Five Minutes Past Hour 38
Five-Minute Intervals—Review 39
Matching Activity Times 40
Five-Minute Intervals—Review 41
Twenty-Five Minutes To Hour—
Teaching Page 42
Twenty-Five Minutes To Hour 43
Twenty-Five Minutes To Hour 44
Twenty Minutes To Hour—Teaching Page .. 45
Twenty Minutes To Hour 46
Twenty Minutes To Hour 47
Ten Minutes To Hour—Teaching Page ... 48
Ten Minutes To Hour 49
Ten Minutes To Hour 50
Five Minutes To Hour—Teaching Page 51
Five Minutes To Hour 52
Five Minutes To Hour 53
Five-Minute Intervals—Review 54
Matching Activity Times 55
Five-Minute Intervals—Review 56
One Hour Earlier—Teaching Page 57
One Hour Earlier 58
Two Hours Earlier—Teaching Page 59
Two Hours Earlier 60
Telling Time—Review 61
Matching Times—Review 62
Telling Time—Review 63
Telling Time—Review 64
Pretest/Posttest T-1
Pretest/Posttest T-2
Pretest/Posttest T-3
Pretest/Posttest T-4
Pretest/Posttest T-5
Pretest/Posttest T-6
Cutouts 71
Reference Sheet ..... **Inside Back Cover**

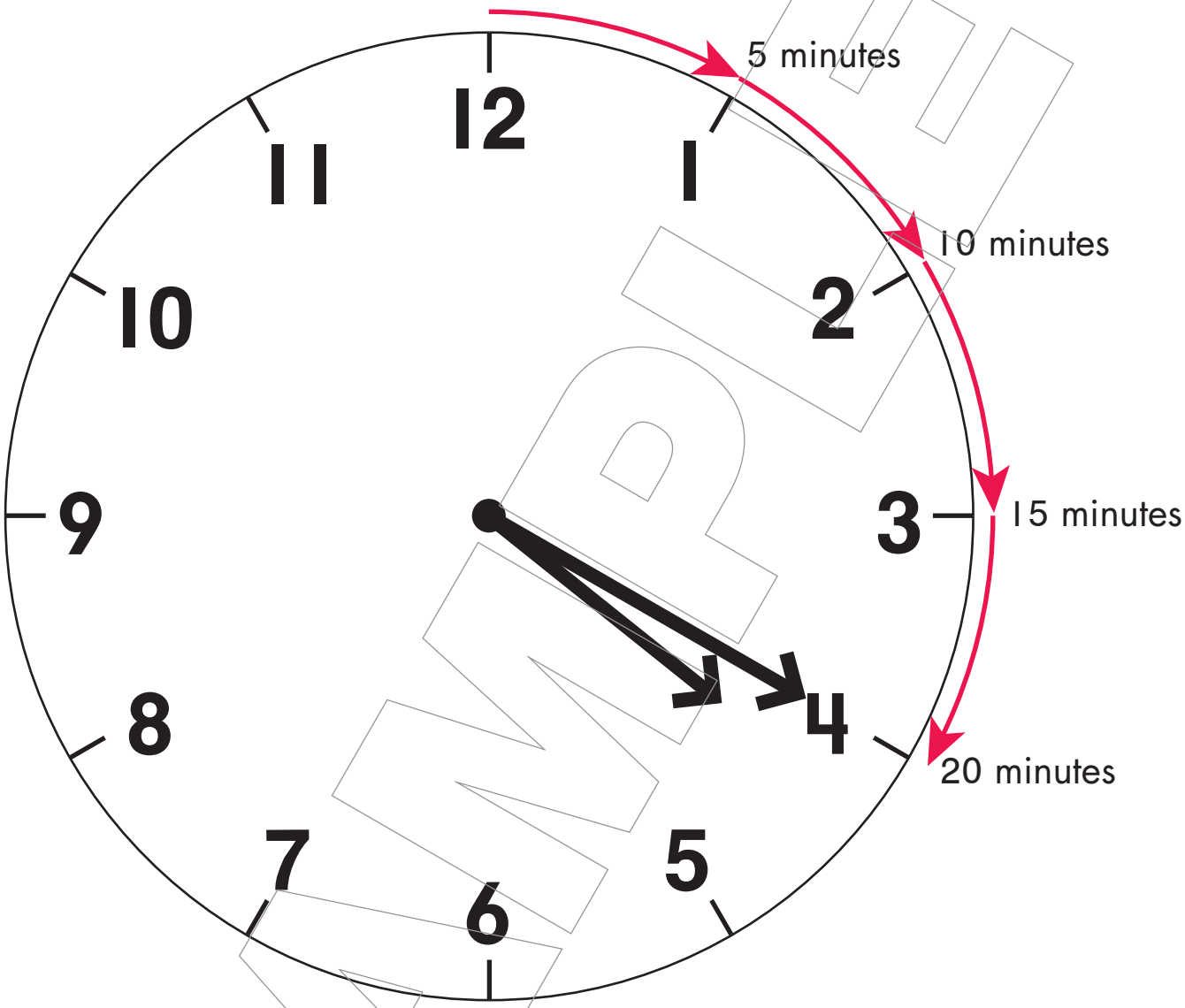

There are 60 minutes in an hour. The numbers on the clock are 5 minutes apart. The minute hand takes 5 minutes to move from one number to the next.

You can skip count to find the number of minutes.

Look at the clock above. The minute hand points to the 4. Start at the 12. Skip count by 5s. Say, "5, 10, 15, 20." The clock shows 20 minutes past the hour. The hour hand is just past 4. So the time is 4:20.

SAMPLE

© The Continental Press, Inc.
DUPLICATING THIS MATERIAL IS ILLEGAL.

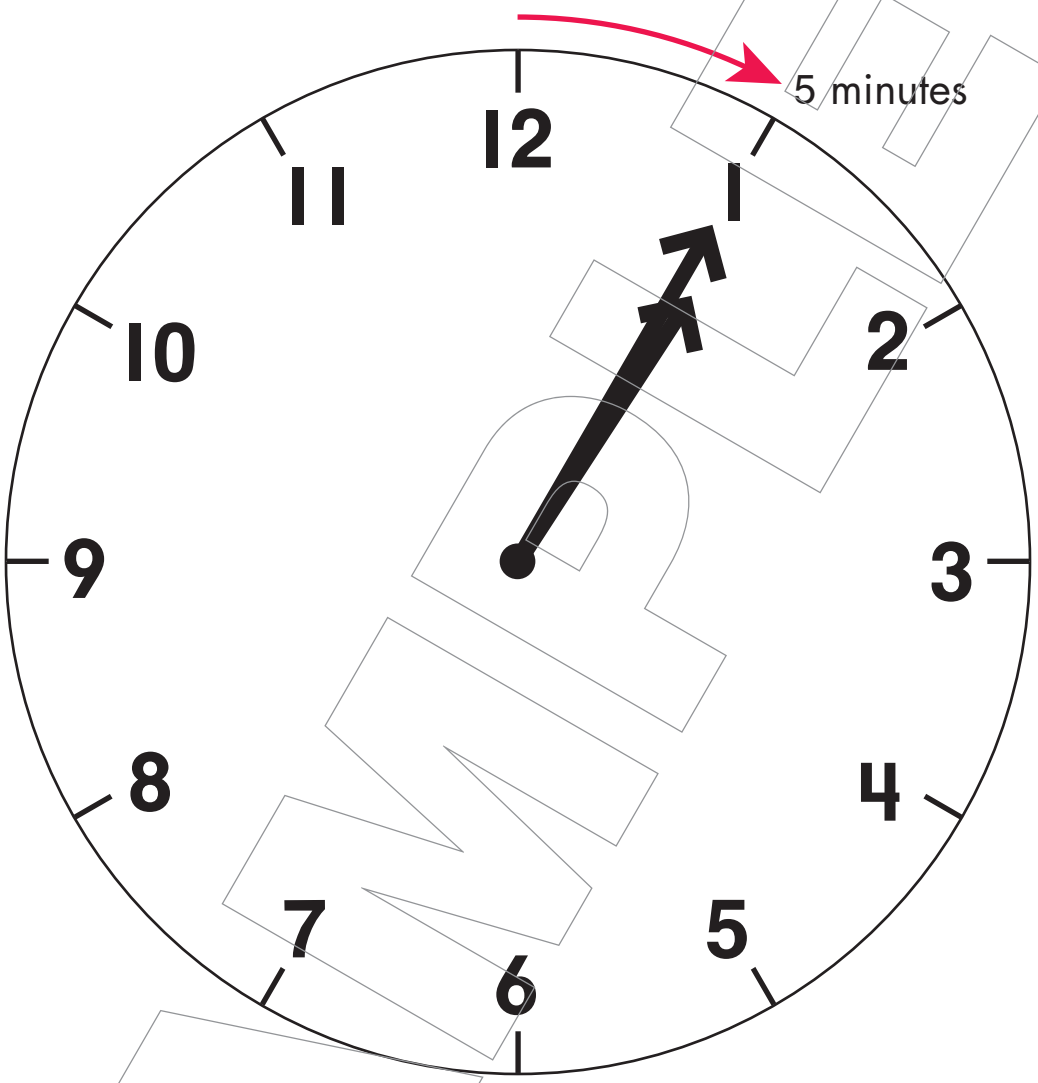

Look at this clock. The hour hand is just past the 1.
The minute hand points to the 1.
This clock shows 5 minutes after 1.

Each number on the clock shows 5 minutes. Start at 12.
Count by 5s.

There are three ways to say this time:

5 minutes after 1
5 minutes past 1
1:05

SAMPLE

© The Continental Press, Inc.
DUPLICATING THIS MATERIAL IS ILLEGAL.